Magnetism

Module 11

Session Slides with Notes

This PDF includes the teaching slides the Integrated MCAT Course (www.integrated-mcat.com). Many of the figures used in this presentation are creations of the Integrated MCAT Course, published under a Creative Commons Attribution NonCommercial ShareAlike License. Attribution information for the public license figures which are not our creations, as well as downloadable teaching slides, can be found at www.integrated-mcat.com/image_archive.php.

Magnetism

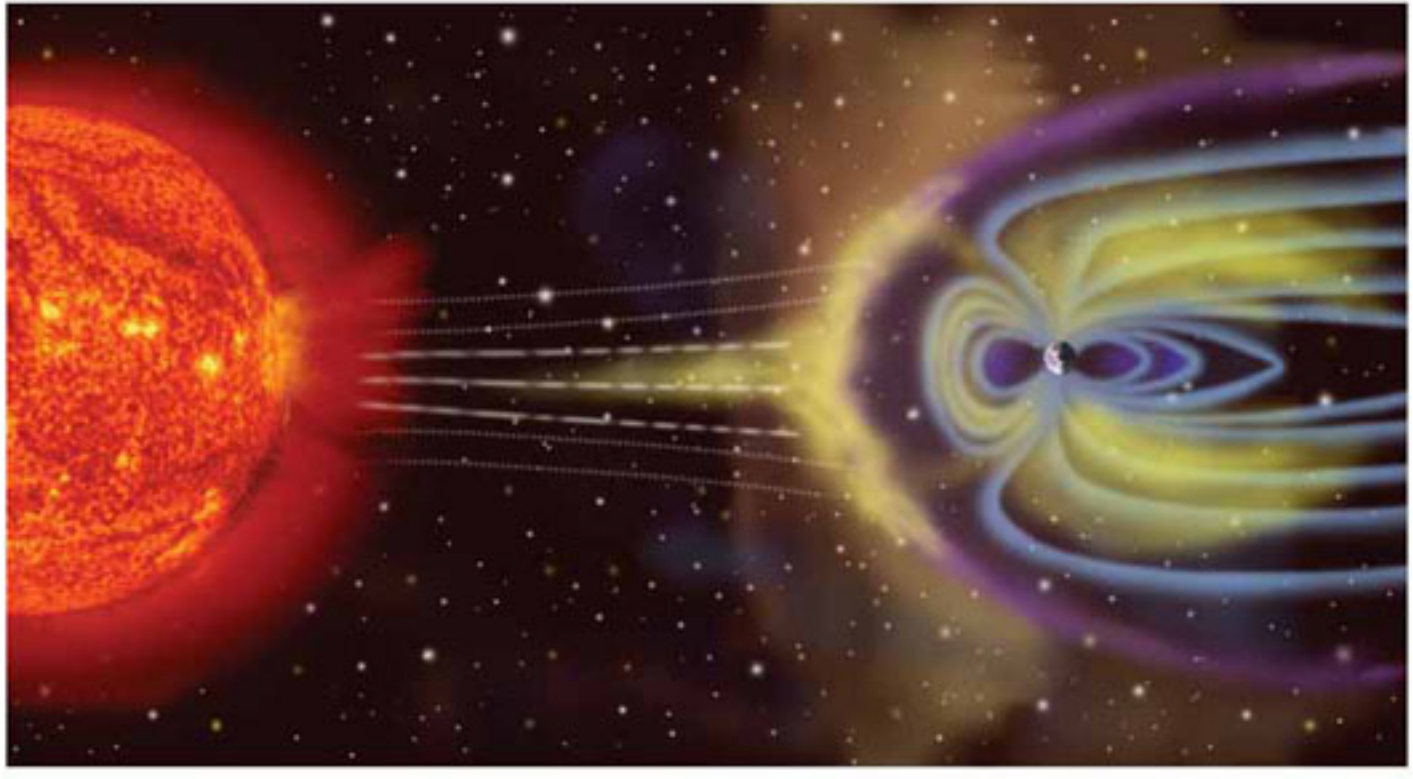

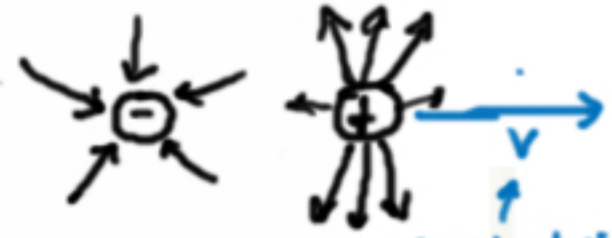

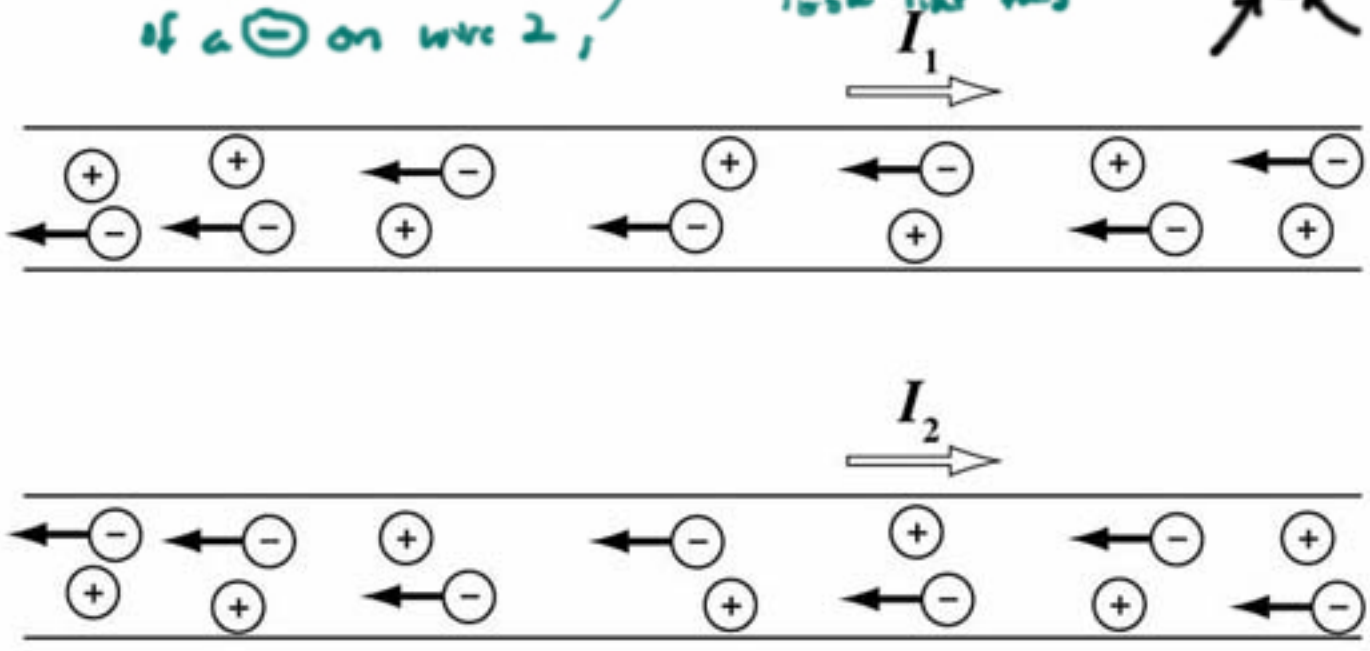

From the P.O.V. (reference frame) of a ⊖ on wire 2,

the charges on wire 1 look like this

speed relative to our charge

due to relativistic length contraction

supplemental

Magnetic Force on a Moving Charge

$$F = qB\,v \sin\theta$$

F	=	magnetic force
q	=	particle charge
B	=	magnetic field strength
v	=	particle speed
θ	=	angle between particle velocity and the magnetic field

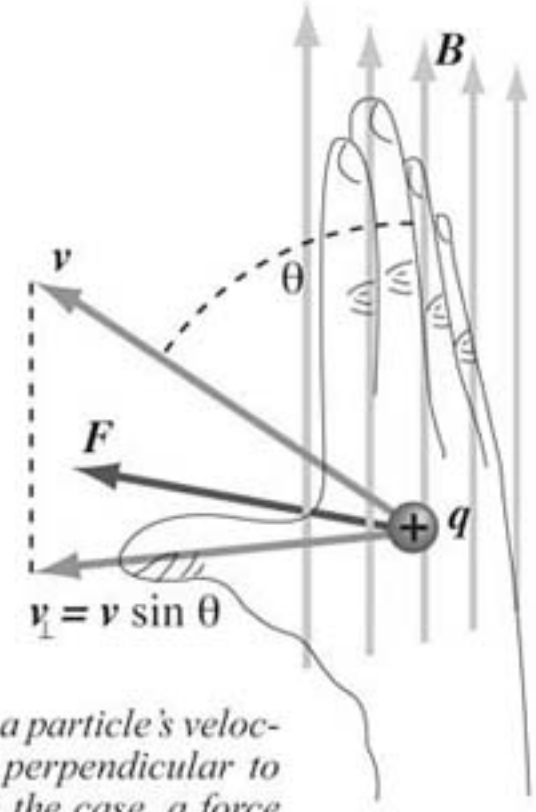

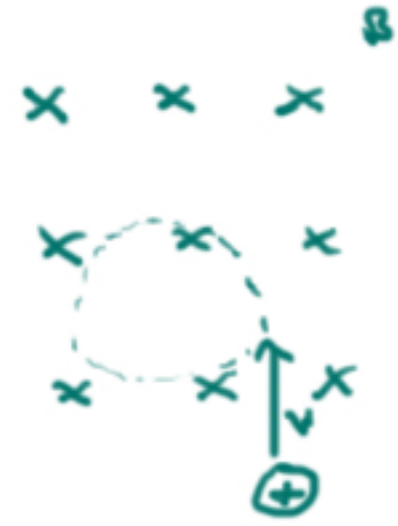

To produce a magnetic force, a particle's velocity must have a component perpendicular to the magnetic field. If that is the case, a force is produced perpendicular to both the field and the particle's velocity.

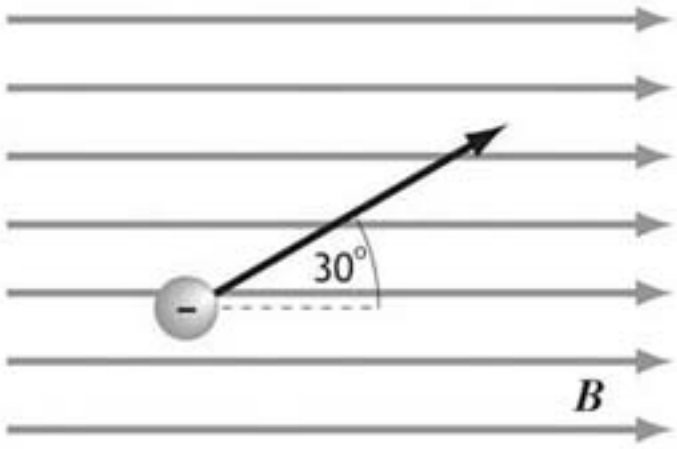

A beta (β^-) particle (charge -1.6×10^{-19} C) moves at a speed of 1×10^5 m/s at an angle of 30° to a uniform 20T magnetic field in the plane of the image at right. What is the magnetic force on the particle?

a. 1.6×10^{-13} N directed out of the plane

b. 1.6×10^{-13} N directed into the plane

c. $\sqrt{3} \times 10^{-13}$ N directed out of the plane

d. there is no magnetic force on the particle

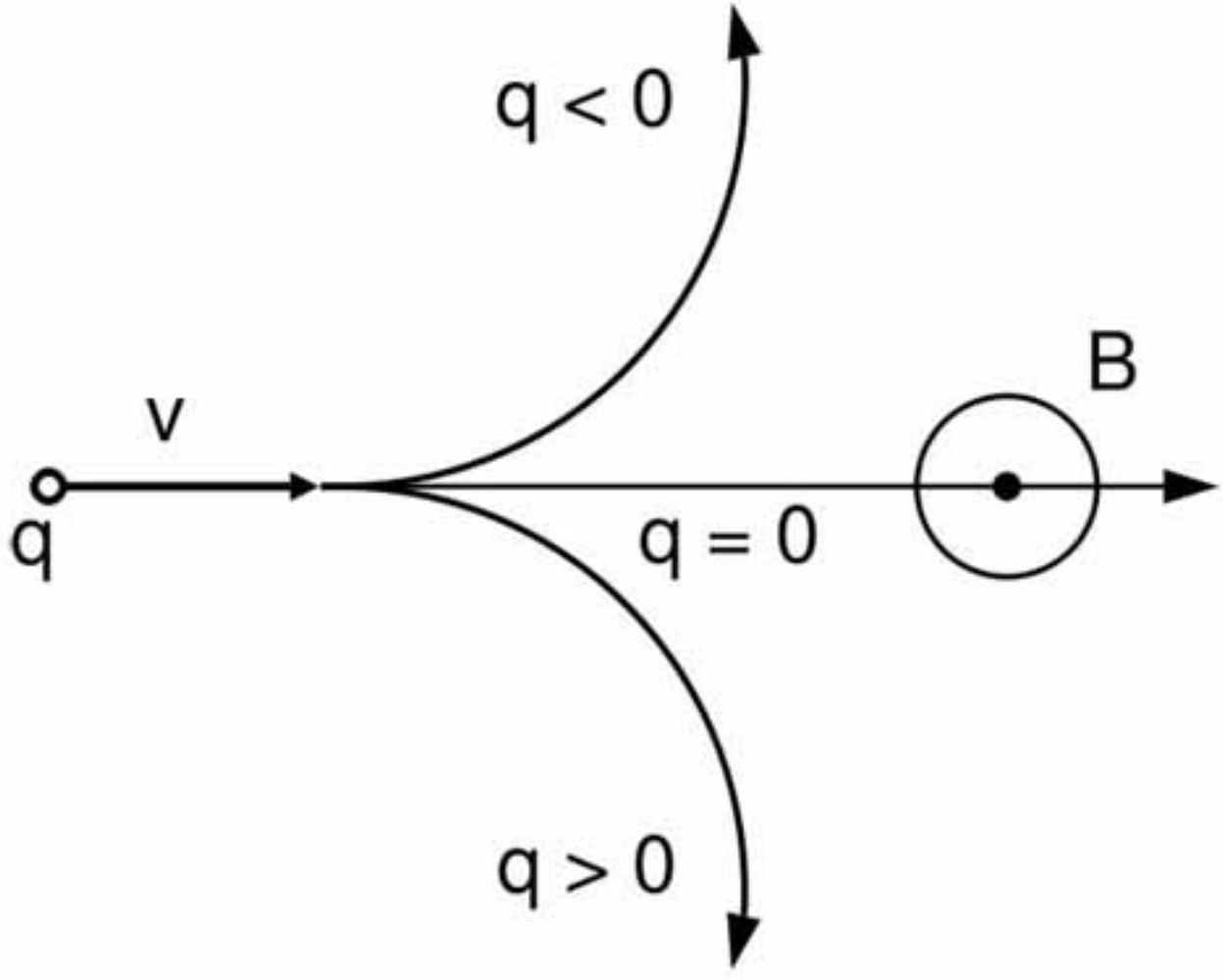

$F = qBv_\perp$

q < 0
B
v
q
q = 0
q > 0

The figure at right shows the instantaneous velocity of a positively charged particle within a uniform magnetic field. Particle velocity is perpendicular to the magnetic field (directed into the plane). Which of the following images best represents possible subsequent motion of the particle?

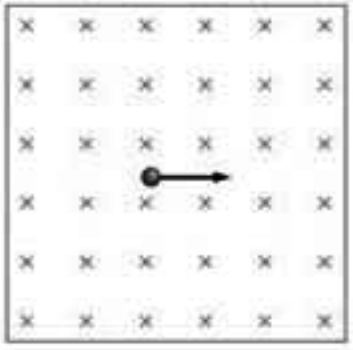

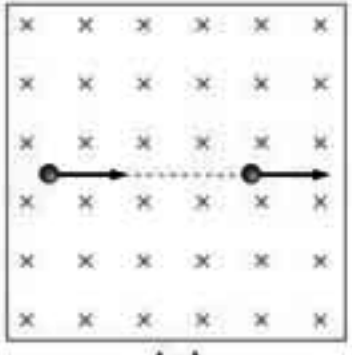

(a)

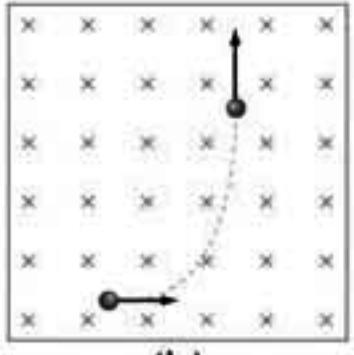

(b)

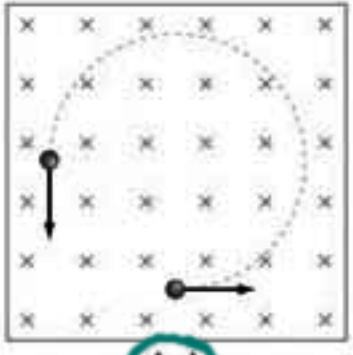

(c)

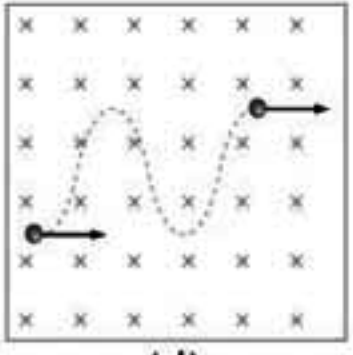

(d)

The answer is (c)

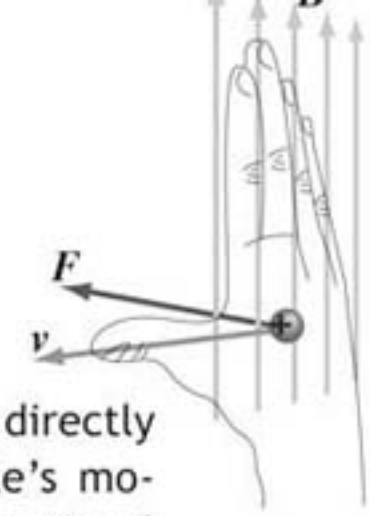

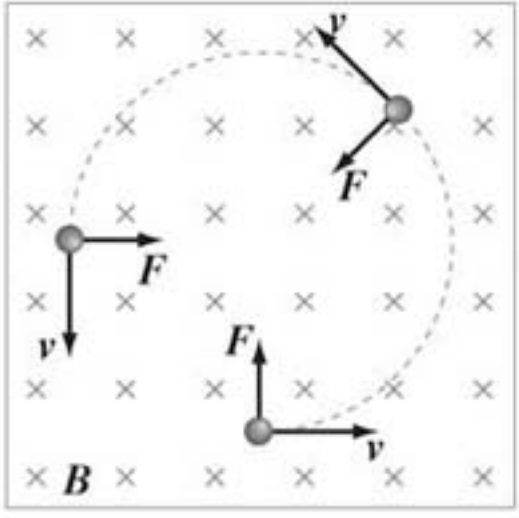

The magnetic force is perpendicular both to the particle velocity and to the magnetic field. The particle moves in a circle. The magnetic force is a *centripetal force*.

$$F = qvB = \frac{mv^2}{r}$$

The radius of the circle is directly proportional to the particle's momentum, and inversely proportional to the charge and magnetic field strength.

$$r = \frac{mv}{qB}$$

The angular frequency of a particle trapped in circular motion within a uniform magnetic field is called the *cyclotron frequency*.

NOTE THAT THE MAGNETIC FORCE IS PERPENDICULAR TO VELOCITY (AND INSTANTANEOUS DISPLACEMENT), SO A STEADY MAGNETIC FIELD DOES NO WORK ON A CHARGED PARTICLE. ITS DIRECTION CHANGES, BUT WITH NO DISSIPATION, KINETIC ENERGY IS CONSTANT.

© 2005 J WETZEL

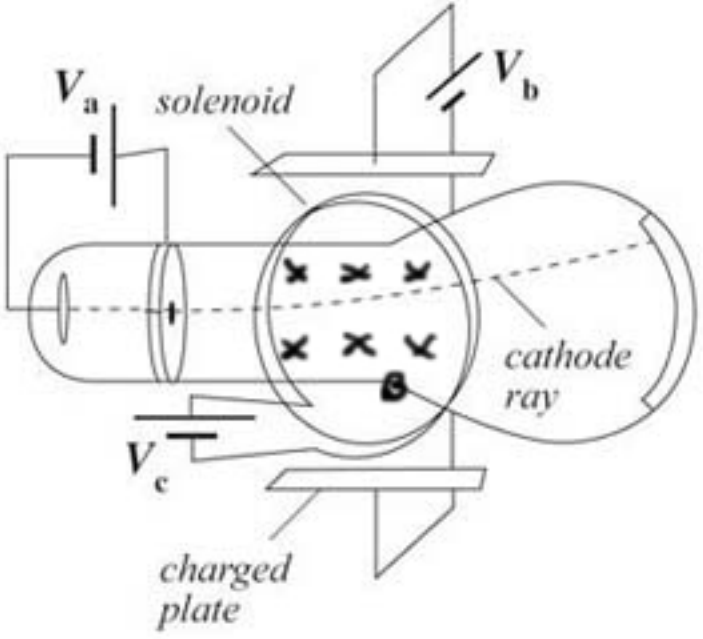

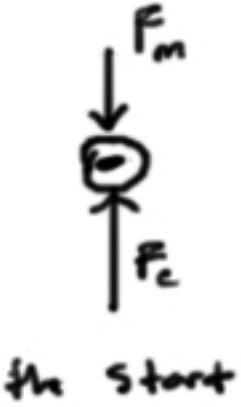

The magnetic force produced by the solenoid current upon the cathode ray at right opposes the electrostatic force produced by the charged plates. Which of the following by itself could straighten the beam so that it strikes the center of the phosphorescent screen?

I. Increasing V_a

II. Decreasing V_a

III. Increasing V_b

IV. Increasing V_c

a. II only b. IV only c. I or IV d. I, II or III

Magnetic Force on a Segment of Current Carrying Wire

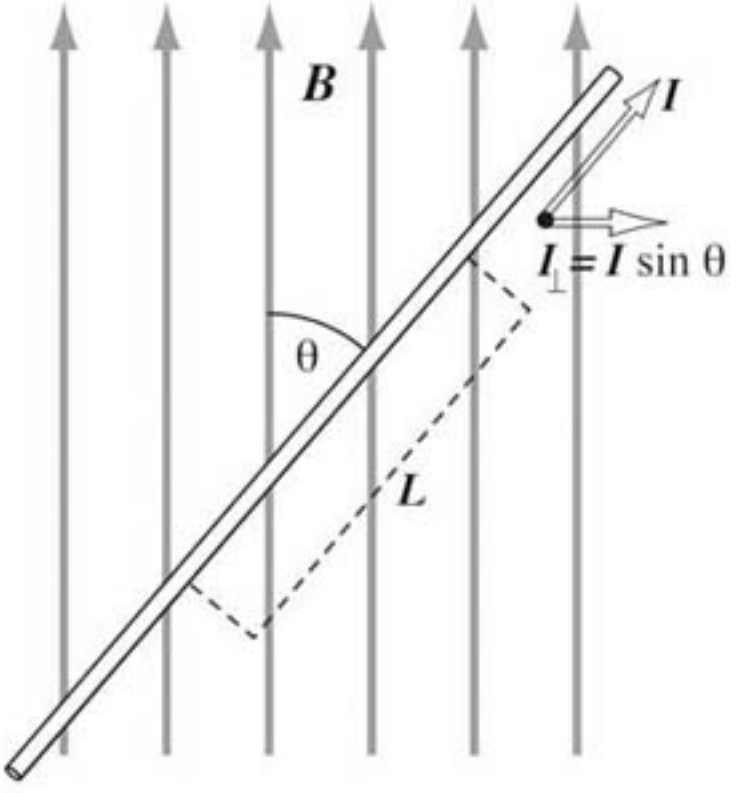

$$F = L B I \sin\theta$$

Supplemental

F = magnetic force on wire segment
L = segment length
B = magnetic field strength
I = current
θ = angle between the current and the magnetic field

Magnetic force is directed out of the plane of the image.

Torque on a Current Loop within a Uniform Magnetic Field

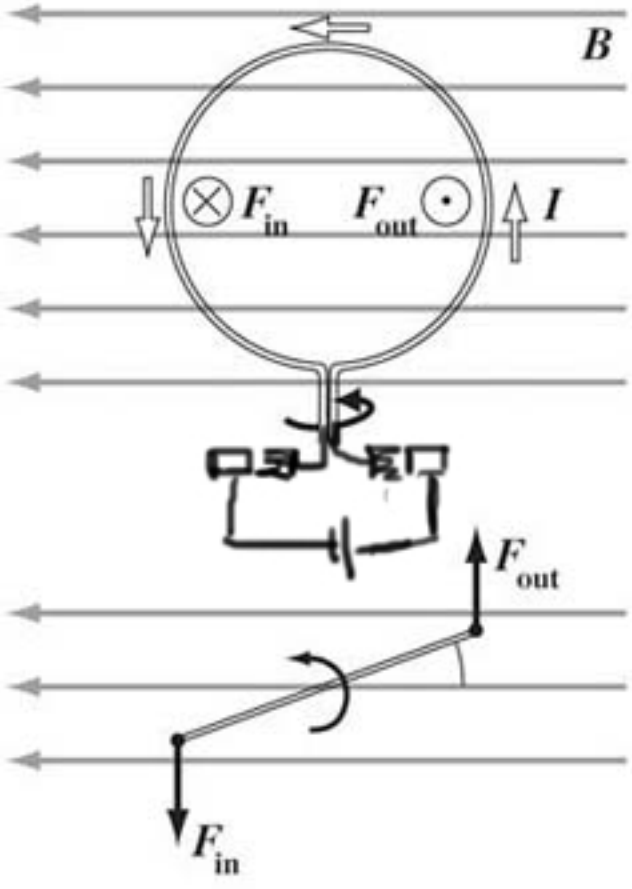

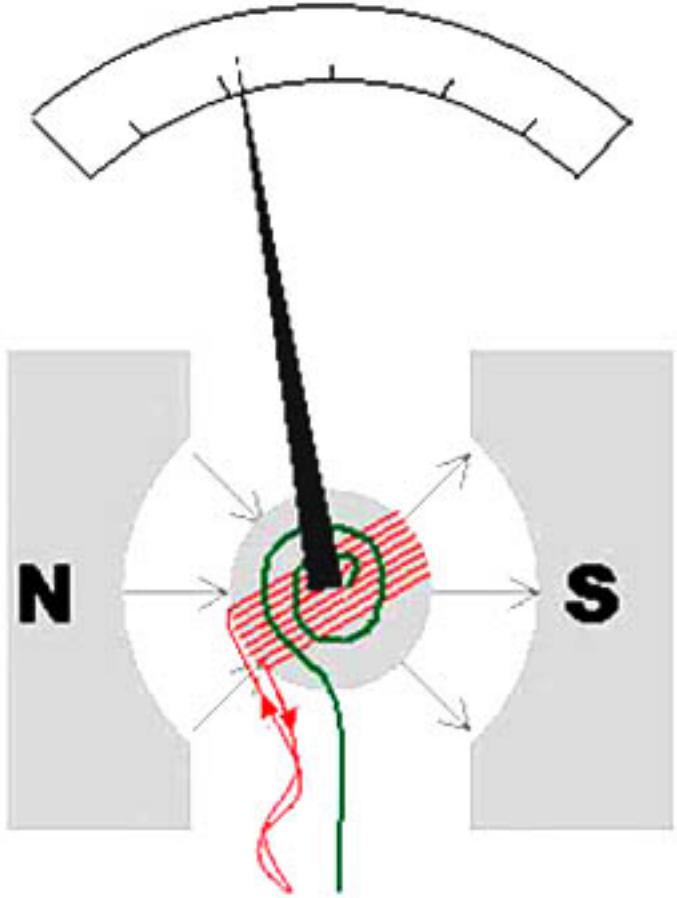

$$\tau = IAB \cos \phi$$

τ = torque on current loop
I = current
A = area of loop
B = magnetic field strength
ϕ = angle between the loop plane and the magnetic field

galvanometer to measure current

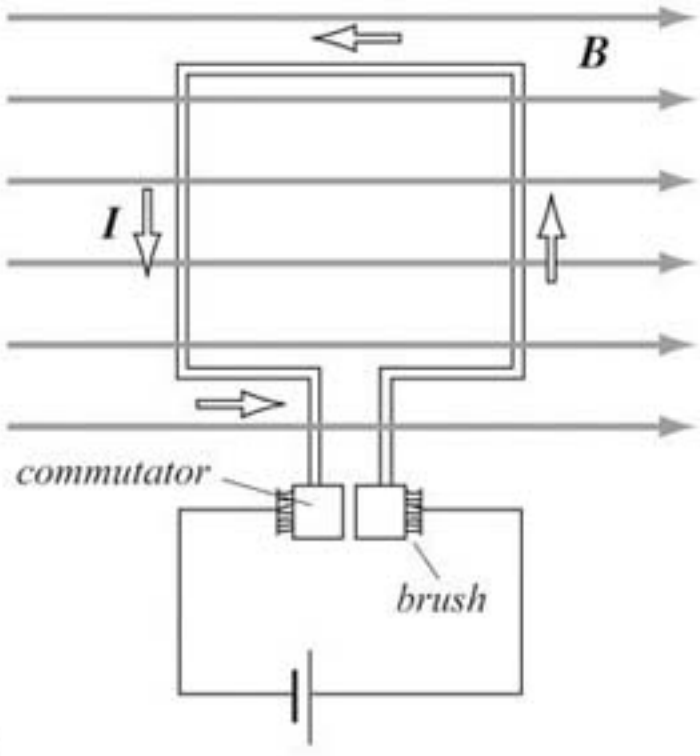

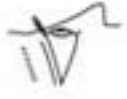

From the point of view depicted in the figure at right, which of the following occurs when current is supplied to the loop at right?

a. the loop rotates clockwise

b. the loop rotates counter-clockwise

c. the loop is compressed

d. there is no net torque on the loop

POV

Magnetic Field of a Straight Current Carrying Wire

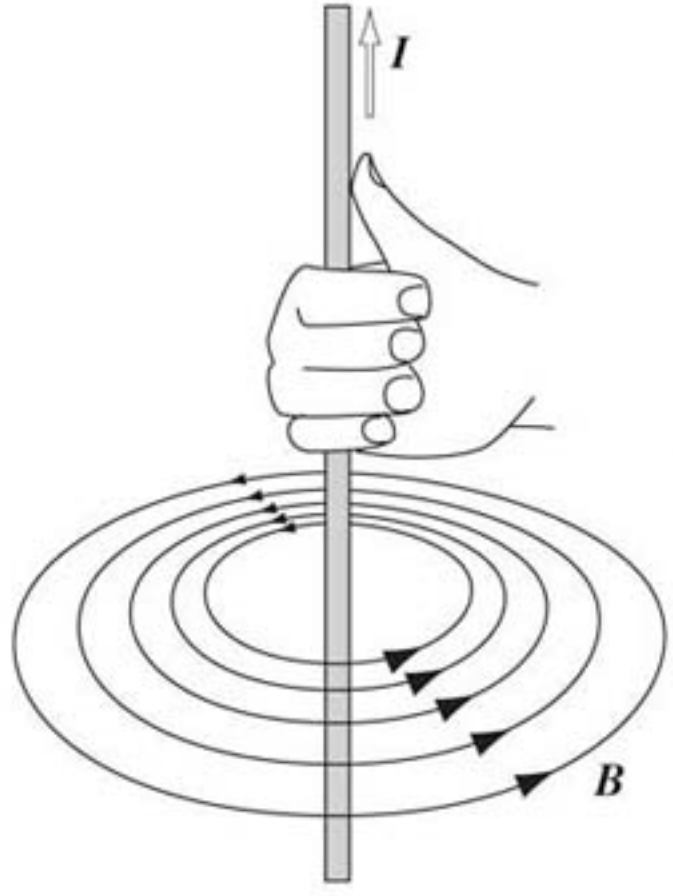

$$B = \frac{\mu_0 I}{2\pi d}$$

B = magnetic field strength at distance d
I = current
μ_0 = pemeability of free space ($4\pi \times 10^{-7}$ T m/A)
d = distance from the wire

2nd right hand rule

to determine the magnetic field of a current.

Ampere's Law

For any closed loop path, the sum of the products of the length elements and the magnetic field in the direction of the length elements is proportional to the electric current enclosed in the loop (magnetic permeability, μ_0, is the constant of proportionality).

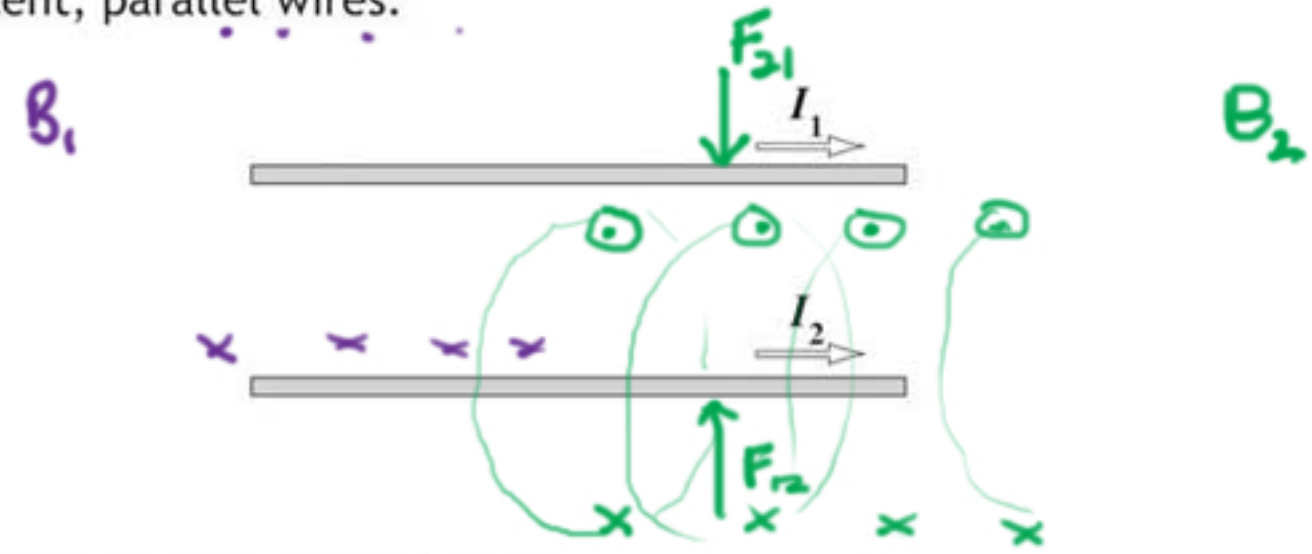

When electric current is flowing in the same direction through two, adjacent, parallel wires:

a. The wires attract each other

b. The wires repel each other

c. The wires do not interact

d. The wires generate an alternating current

The answer is (d)

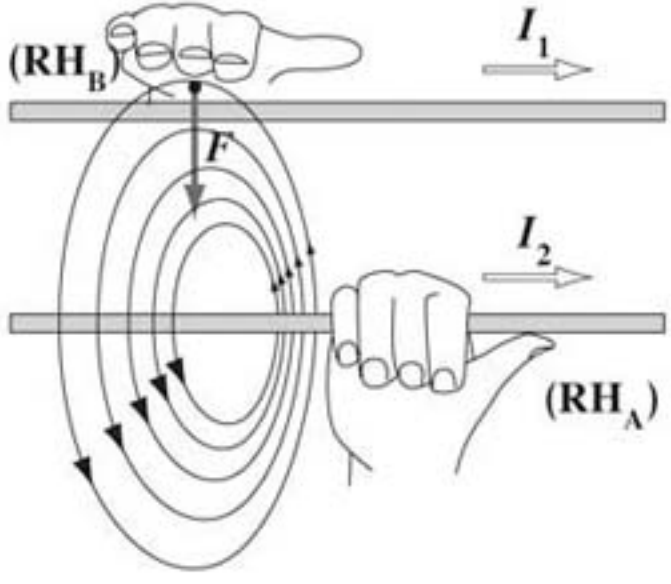

Use both right hand rules: Use the first rule, (RH_A), to predict the orientation of a field produced by the current of one of the wires. The second rule, (RH_B), predicts the orientation of the magnetic force (of course, each wire feels an equal and opposite attractive force).

With your thumb of your right hand in the direction of the component of the current that is perpendicular to the magnetic field from the other wire and your fingers in the direction of that field, the direction of the magnetic force is out of your palm.

Point the thumb of your right hand in the direction of positive current, then wrap your fingers around the wire to show orientation of the magnetic field.

PARALLEL WIRES WITH CURRENT IN THE SAME DIRECTION ATTRACT EACH OTHER. PARALLEL WIRES WITH CURRENT IN THE OPPOSITE DIRECTION REPEL EACH OTHER. PERPENDICULAR WIRES DO NOT INTERACT.

© 2005 J WETZEL

Magnetic Fields Produced by Various Current Geometries

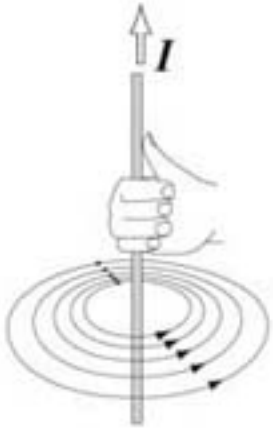

$$B = \frac{\mu_0 I}{2\pi d}$$

B = magnetic field strength
I = current
μ_0 = pemeability of free space ($4\pi \times 10^{-7}$ T m/A)
d = distance from the wire

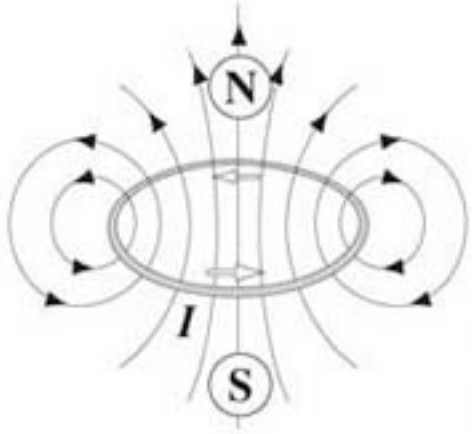

$$B = \frac{\mu_0 I}{2r}$$

B = magnetic field strength at loop center
r = radius

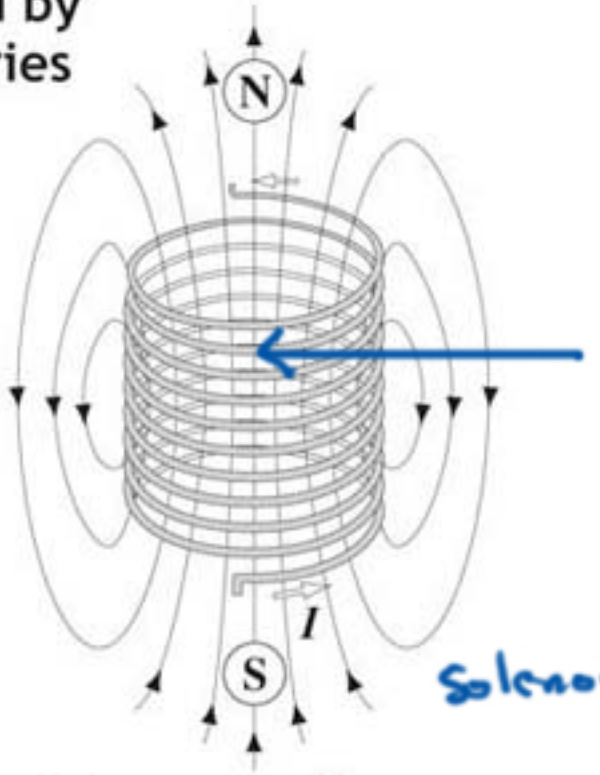

inside is a uniform magnetic field

solenoid

$$B = n\mu_0 I$$

B = magnetic field strength within the solenoid
n = turns per unit length

formulas are supplementary

Magnetism in matter

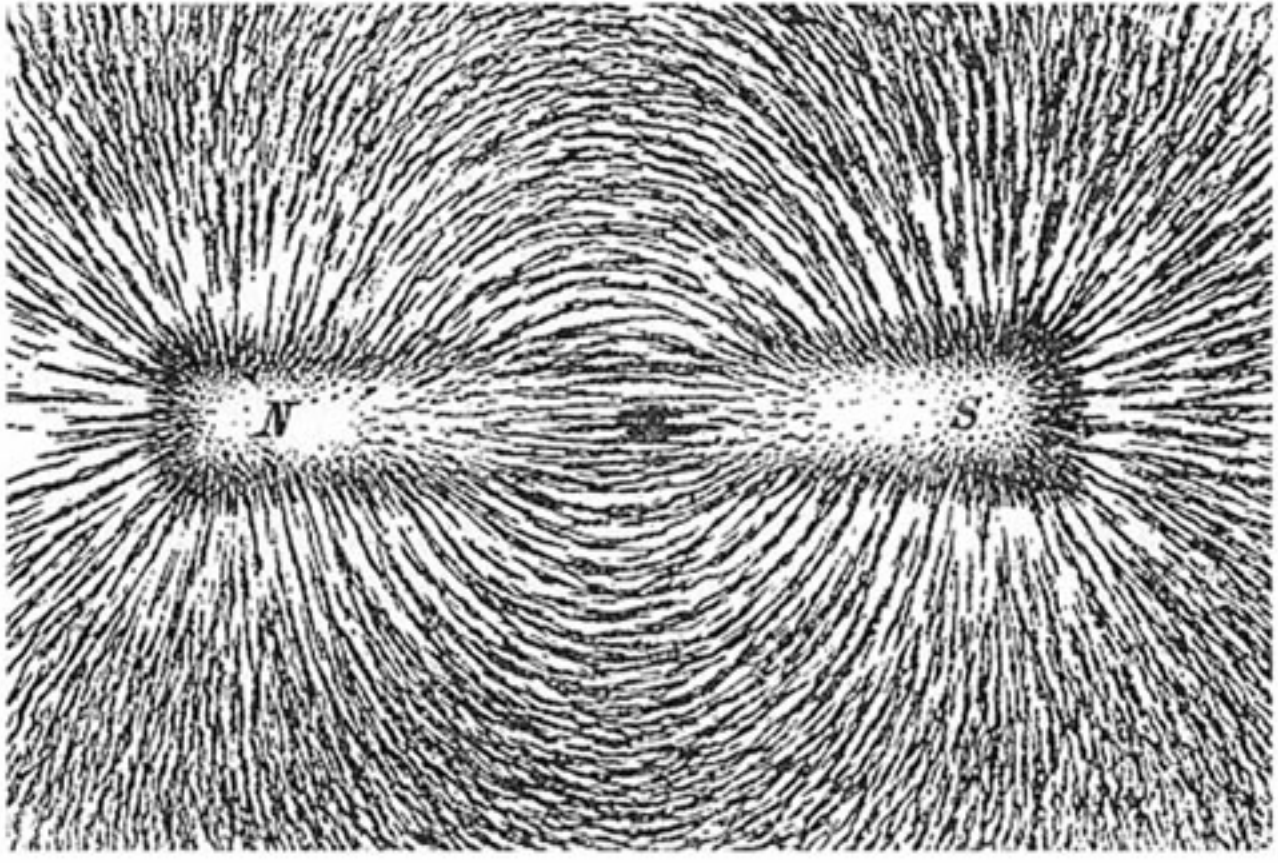

Magnetism in Matter

Paramagnetism

Paramagnetic substances contain electrons within atomic or molecular orbitals that are unpaired, producing net electron spin. Paramagnetic substances are weakly attracted by magnetic fields.

Ferromagnetism

Ferromagnetic substances can be permanently magnetized as randomly oriented electron spins align cooperatively in domains. Ferromagnetism is much stronger than paramagnetism.

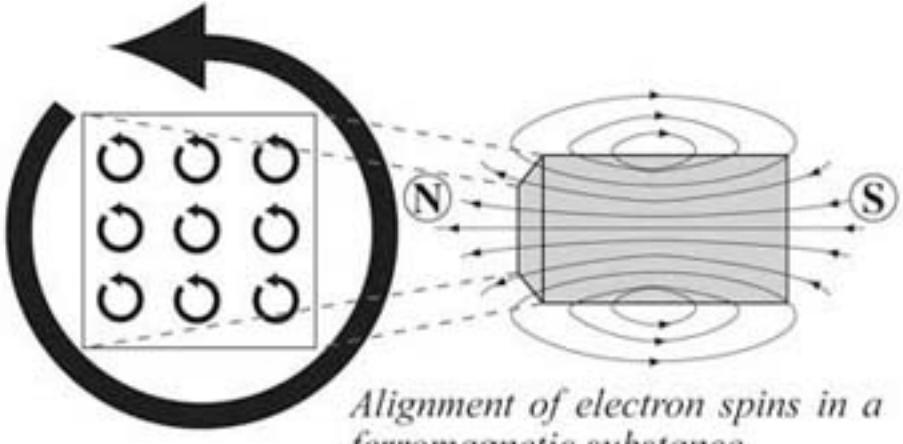

Alignment of electron spins in a ferromagnetic substance.

Diamagnetism

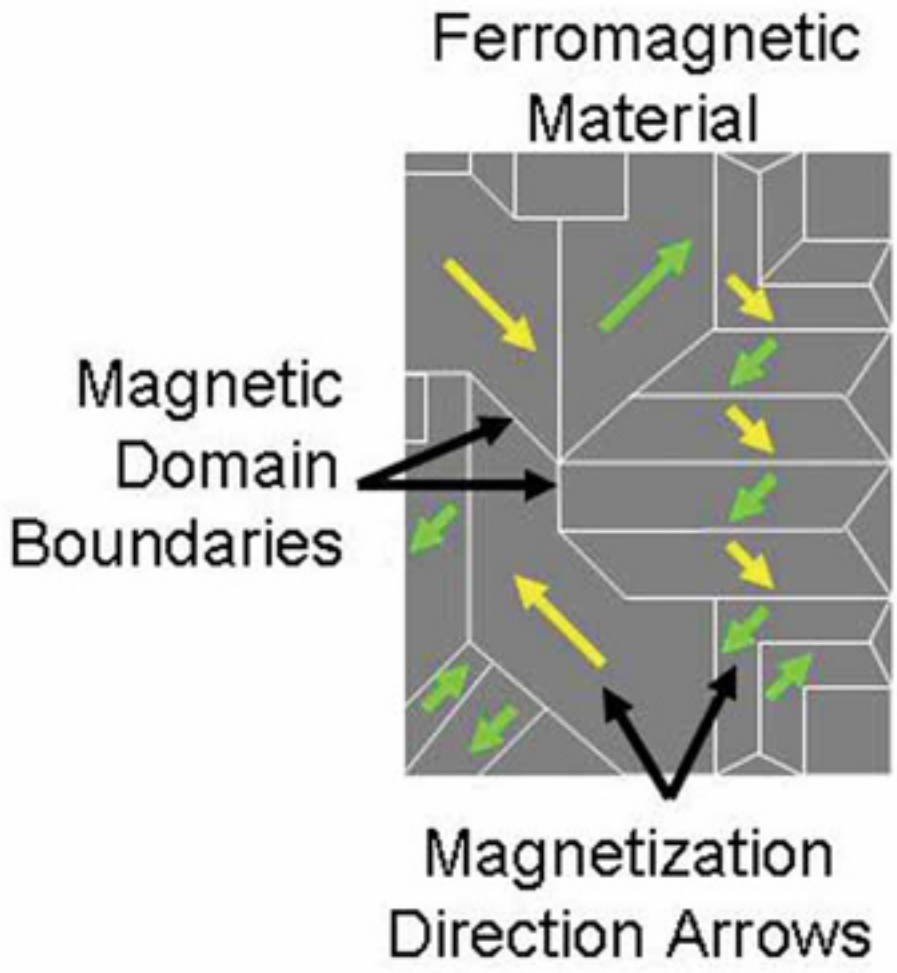

In diamagnetic substances all electrons are paired. Diamagnetic substances are very, very weakly repelled by magnetic fields, a much weaker interaction than either paramagnetism or ferromagnetism.

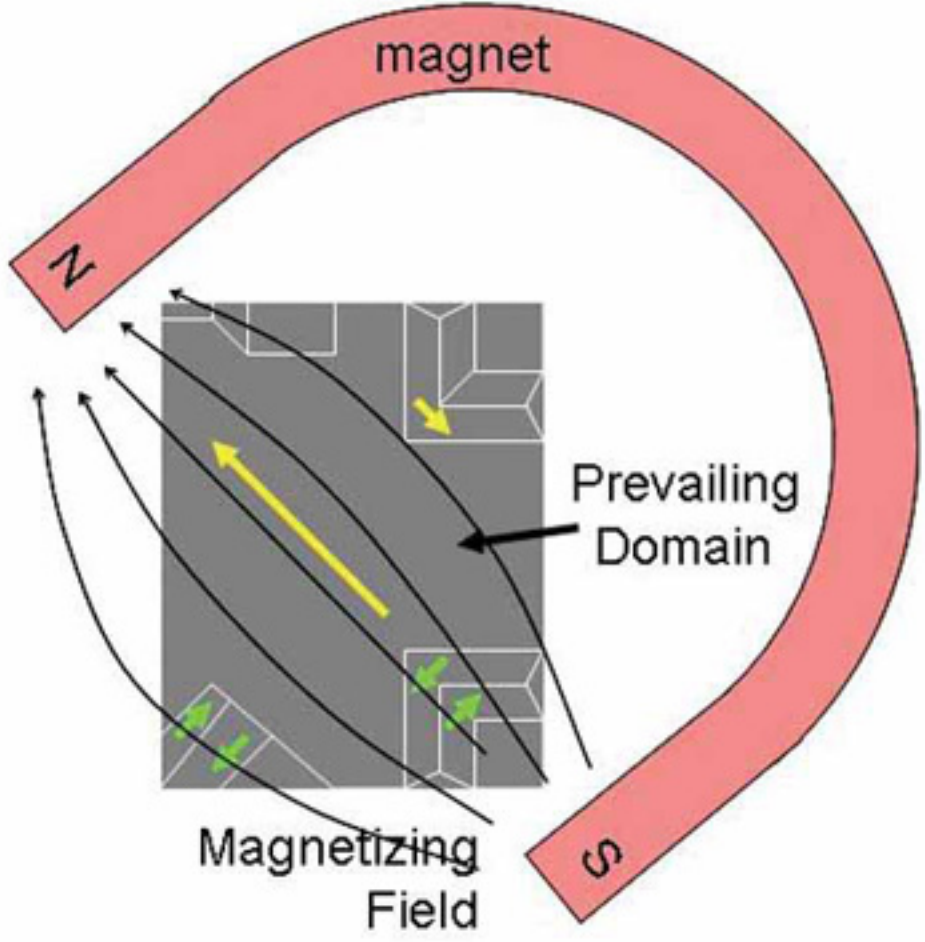

Ferromagnetic
Material
Magnetic
Domain
Boundaries
Magnetization
Direction Arrows

magnet
N
S
Prevailing
Domain
Magnetizing
Field